Counting Word Problems for 1st Grade

Questions

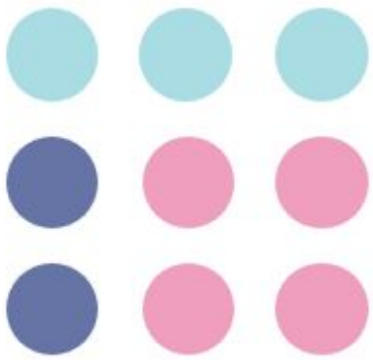

1. How many pink circles can you count?
2. How many purple circles can you count?

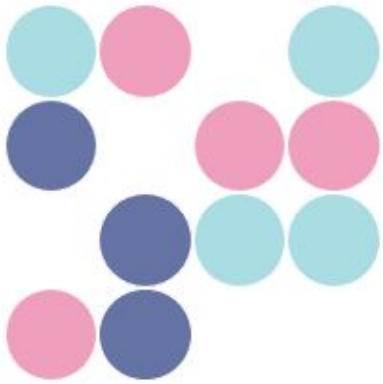

3 How many blue circles can you count?
4. How many pink circles can you count?

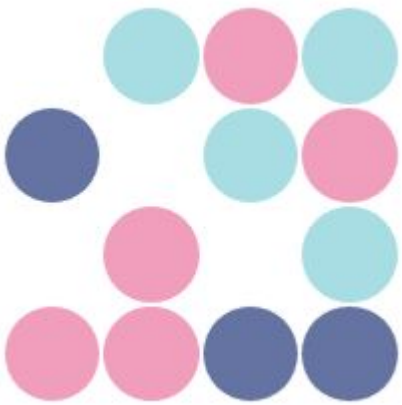

5. How many circles are in the top row?
6. How many circles are pink?

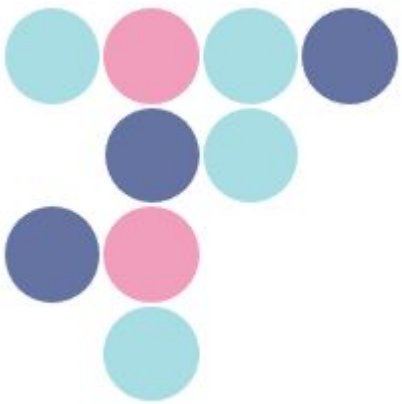

7. How many circles are blue?
8. Are there more blue circles or purple circles?

Counting Word Problems for 1st Grade

Questions

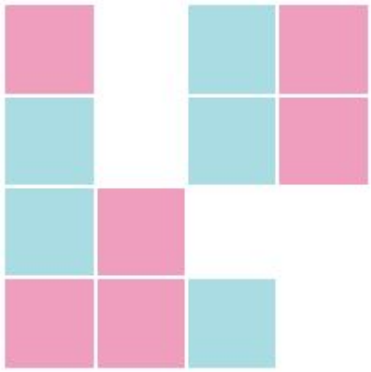

9. How many pink squares can you count?
10. How many blue squares can you count?

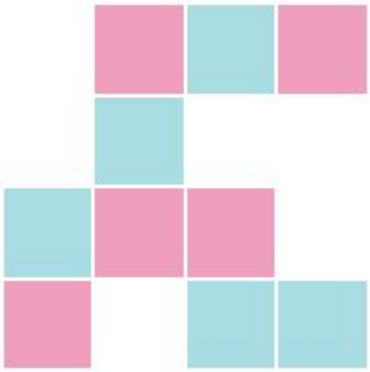

11 How many blue squares can you count?
12. Are there more blue squares or pink squares?

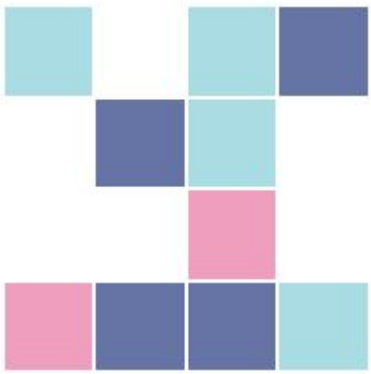

13. How many purple squares are there?
14. How many squares are pink?

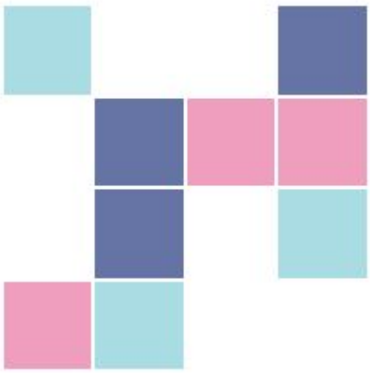

15. How many squares are blue?
16. How many squares are there in total?

Counting Word Problems for 1st Grade

Answers

1. **4**
2. **2**
3. **4**
4. **4**
5. **3**
6. **5**
7. **4**
8. **6**
   There are 4 blue circles and only 3 purple circles. Therefore, there are more blue circles than purple.
9. **6**
10. **5**
11. **5**
12. **They are equal!**
    There are 5 blue squares and 5 pink squares. That means that they are equal.
13. **4**
14. **2**
15. **3**
16. **9**